＜例題１＞　左端の形を点線のところで切ると、右側のどの形になりますか？２つ見つけて、○をつけましょう。

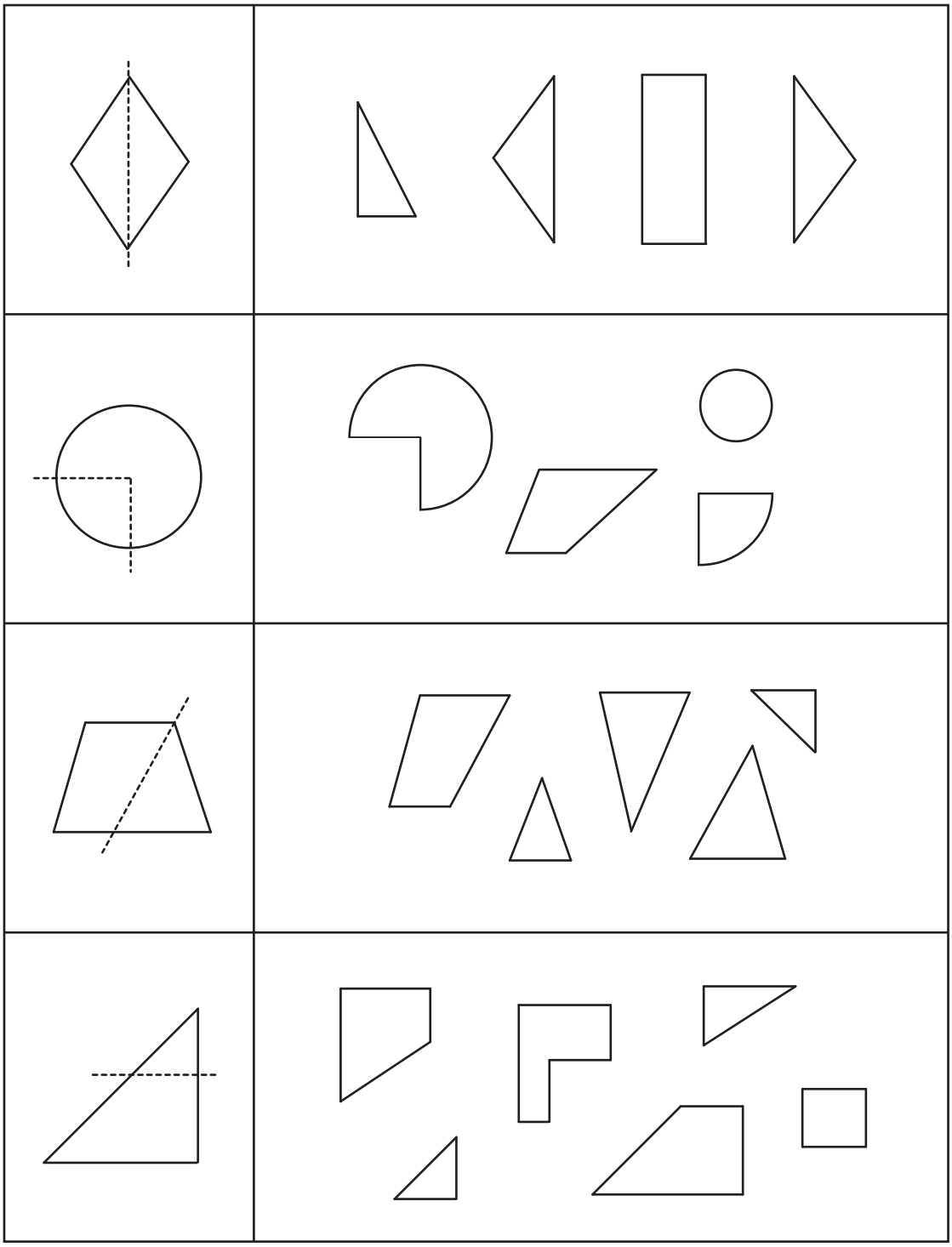

＜例題11＞の類題①　左端の形を作るには、右のどの積み木が必要ですか？見つけて、○をつけましょう。

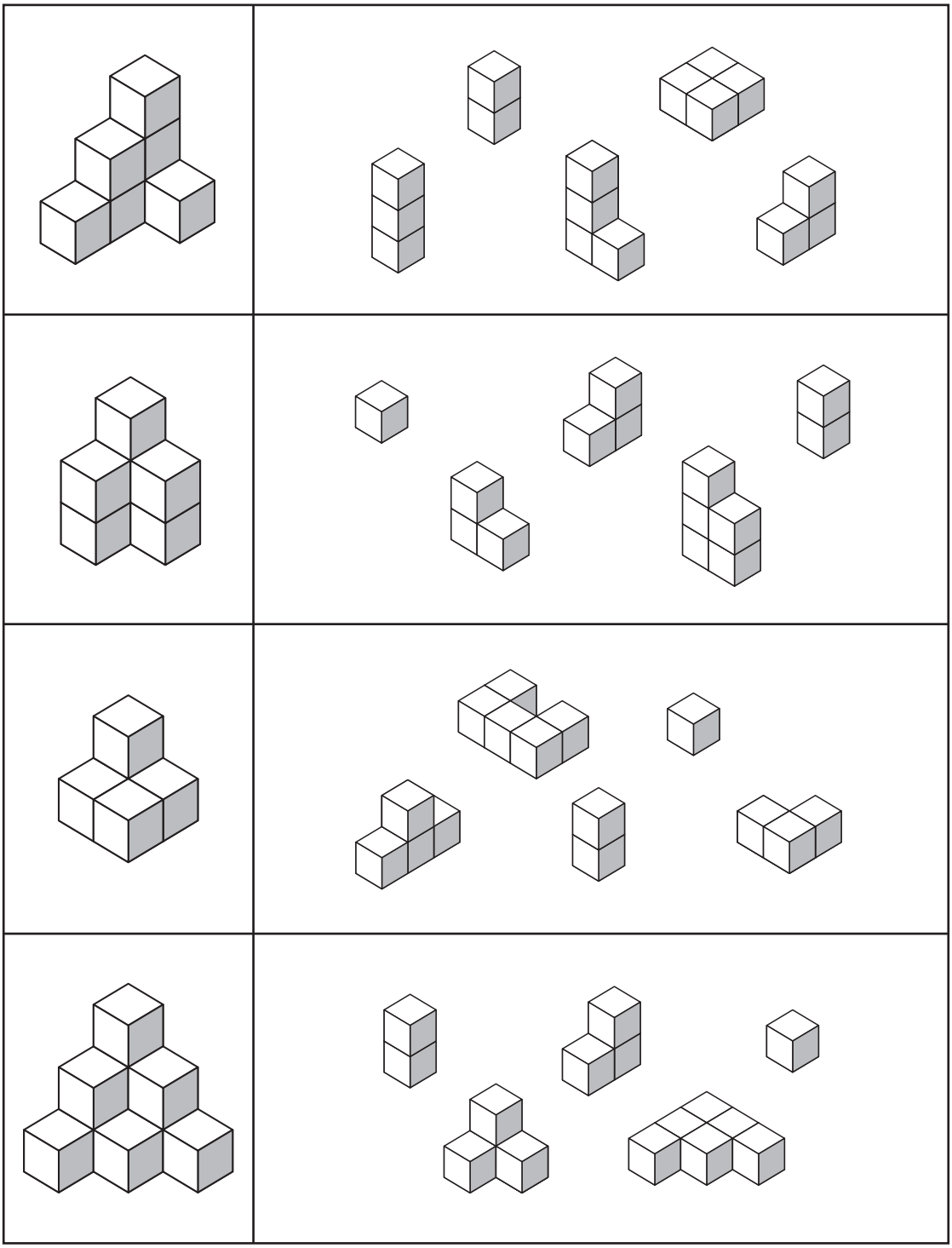